RESOLVA AS SUBTRAÇÕES.

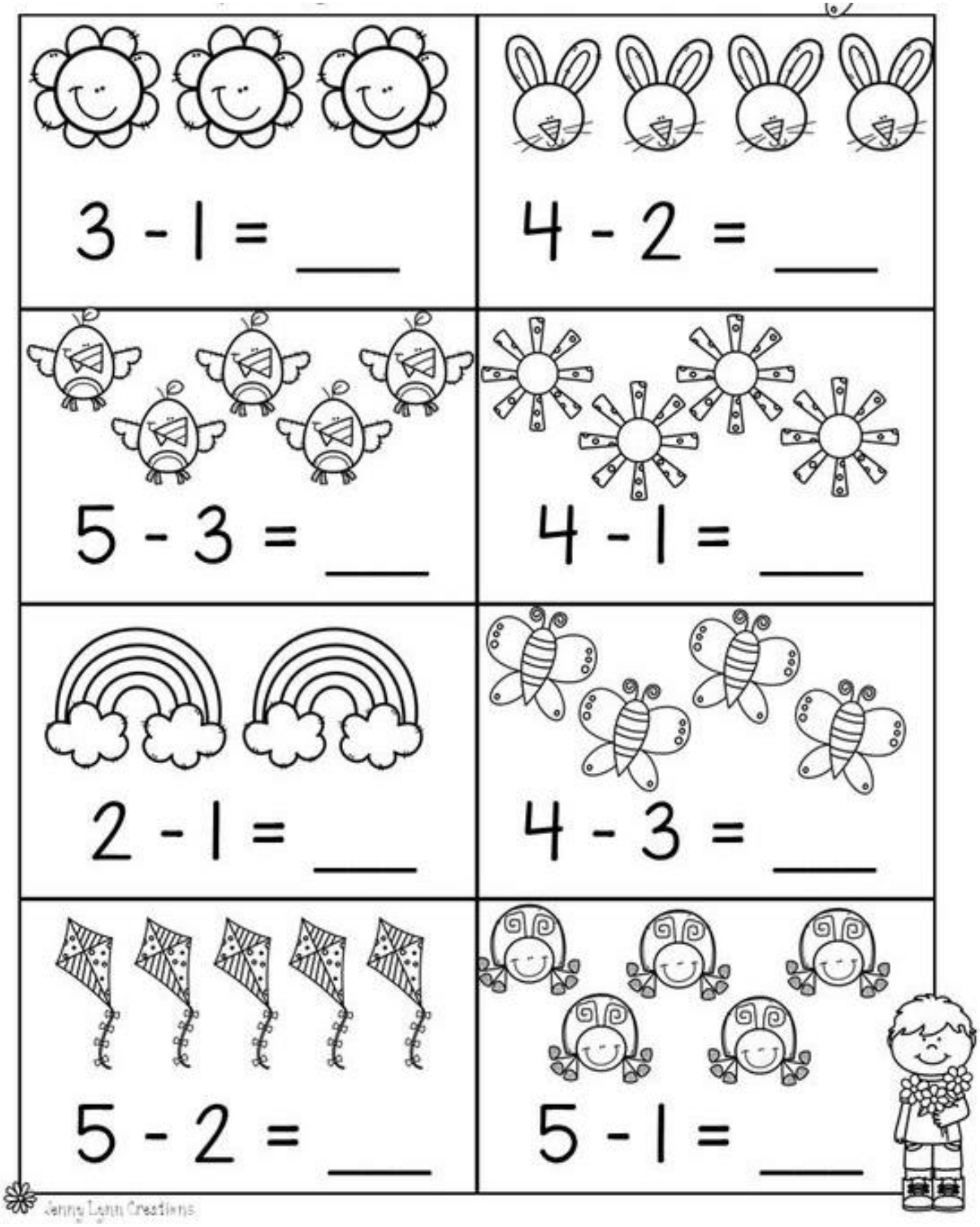

NOME:_____ DATA: **23/11/2021**

JARDIM II - Prof.ª _____